Add and Subtract positive and negative numbers

1. Calculate:

(a) $-5 + 8$ **(b)** $-2 - 11$ **(c)** $-9 + (-4)$

(d) $18 - (-3)$ **(e)** $-21 - (-5)$ **(f)** $8 + (-6)$ [6]

2. The temperature in Aberdeen one morning is -2°C. During the day the temperature rises by 9 degrees.

What is the temperature now? [1]

3. Yesterday Frank's bank balance was £215. Today it is – £47.

How much has Frank spent? [1]

4.

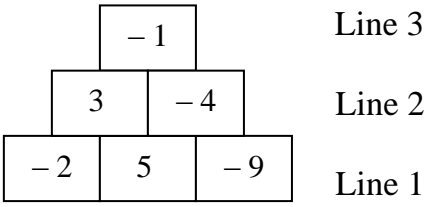

In the triangular number table shown opposite,
Line 2 is formed by adding the 2 cells directly below in Line 1. (– 2 + 5 = 3)
Line 3 is formed by adding the 2 cells directly below in Line 2. (3 + (– 4) = – 1)

Using the same rules as above copy and complete the tables below.

(a)

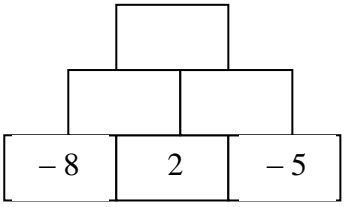

[3]

(b)

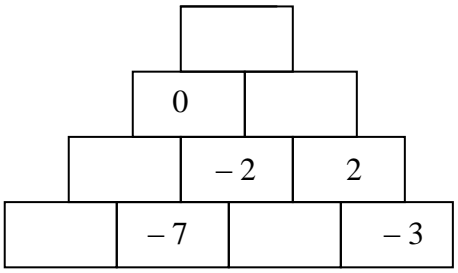

[6]

5. Freezers operate at different temperatures depending on their star ratings.
A 1 star freezer operates at -6°C and a 2 star at -12°C.

What is the difference in the operating temperatures of these two freezers? [1]

[22 marks]